Data Analysis & Graphics Using R, 3rd edn – Solutions to Exercises (April 30, 2010)

Preliminaries

```
> library(DAAG)
```

Exercise 2
For each of the data sets `elastic1` and `elastic2`, determine the regression of stretch on distance. In each case determine

(i) fitted values and standard errors of fitted values and

(ii) the R^2 statistic. Compare the two sets of results. What is the key difference between the two sets of data?

Use the robust regression function `rlm()` from the *MASS* package to fit lines to the data in `elastic1` and `elastic2`. Compare the results with those from use of `lm()`. Compare regression coefficients, standard errors of coefficients, and plots of residuals against fitted values.

The required regressions are as follows:

```
> e1.lm <- lm(distance ~ stretch, data=elastic1)
> e2.lm <- lm(distance ~ stretch, data=elastic2)
```

The fitted values and standard errors of the fits are then:

```
> predict(e1.lm, se.fit=TRUE)

$fit
    1     2     3     4     5     6     7
183.1 235.7 196.3 209.4 170.0 156.9 222.6

$se.fit
[1]  6.587 10.621  5.892  6.587  8.332 10.621  8.332

$df
[1] 5

$residual.scale
[1] 15.59
```

The R^2 statistic, in each case, is obtained as follows:

```
> summary(e1.lm)$r.squared

[1] 0.7992

> summary(e2.lm)$r.squared

[1] 0.9808
```

The standard errors are somewhat smaller for the second data set than for the first, while the R^2 value is much larger for the second than the first. The main reason for the

difference in R^2 is the larger range of `stretch` for the second data set. There is more variation to explain. More specifically

$$
\begin{aligned}
R^2 &= 1 - \frac{(n-2)s^2}{\sum(y-\bar{y}^2)} && (1)\\
&= 1 - \frac{s^2}{\sum(y-\bar{y}^2)/(n-2)} && (2)\\
& && (3)
\end{aligned}
$$

Increasing the range of values greatly increases the denominator. If the line is adequate over the whole of the range, s^2 will, as here, not change much. (For these data, in spite of the greater range, it reduces somewhat.)

The robust regression fits can be obtained as follows:

```
> library(MASS)
> e1.rlm <- rlm(distance ~ stretch, data=elastic1)
> e2.rlm <- rlm(distance ~ stretch, data=elastic2)
```

The robust regression fits can be obtained as follows:

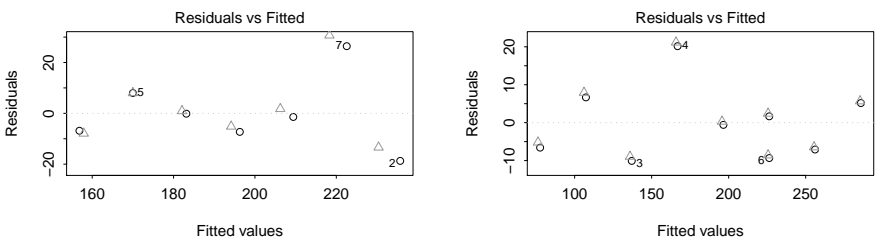

The residual plots can be obtained for `rlm` in the same was as for `lm`. It may however be more insightful to overlay the `rlm` plots on the `lm` plots.

```
> par(mfrow=c(1,2))
> plot(e1.lm, which=1, add.smooth=FALSE)
> points(resid(e1.rlm) ~ fitted(e1.rlm), col=2, pch=2)
> plot(e2.lm, which=1, add.smooth=FALSE)
> points(resid(e2.rlm) ~ fitted(e2.rlm), col=2, pch=2)
> par(mfrow=c(1,1))
```

Figure 1: Overlaid plots of residuals versus fitted values, for the dataframes `elastic1` (left panel) and `elastic2` (right panel). Circles are for the `lm` fit and triangles for the `rlm` fit.

For comparison purposes, we include residual plots for the ordinary regression fits. Note, in particular, how the robust regression has reduced the weight of the outlying observation in the first data set. The residual at that point is larger than it was using ordinary least-squares. The residual plots for the ordinary and robust fits are very similar for the second data set, since there are no outlying observations.

As can be seen in the summaries below, the ordinary and robust fits for the first data set give quite different estimates of the slope and intercept. The robust fit is more in line with both sets of results obtained for the second data set.

Note also the downward effect of the robust regression on the residual standard error. This is again due to the down-weighting of the outlying observation.

For further details, run the following code:

```
> summary(e1.rlm)
> summary(e1.lm)
> summary(e2.rlm)
> summary(e2.lm)
```

Exercise 3
Using the data frame `cars` (*datasets*), plot `distance` (i.e. stopping distance) versus `speed`. Fit a line to this relationship, and plot the line. Then try fitting and plotting a quadratic curve. Does the quadratic curve give a useful improvement to the fit? [Readers who have studied the relevant physics might develop a model for the change in stopping distance with speed, and check the data against this model.]

The data can be plotted using

```
> plot(dist ~ speed, data=cars, xlab="stopping distance", pch=16)
```

The linear model can be fit, and a line added, as follows:

```
> cars.lm <- lm(dist ~ speed, data=cars)
> abline(cars.lm)
```

One way of fitting a quadratic curve to the data is as follows:

```
> cars.lm2 <- lm(dist ~ speed + I(speed^2), data=cars)
```

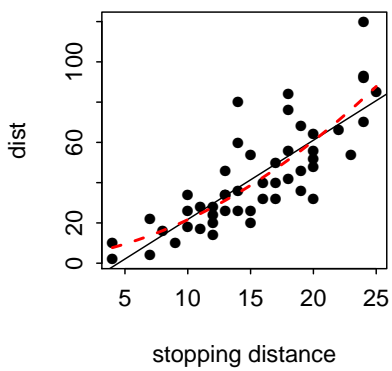

Figure 2: Quadratic curve fitted to car data.

The following overlays the quadratic curve:

Here is the graph

```
> xval <- pretty(cars$speed, 50)
> hat2 <- predict(cars.lm2,
+                 newdata=list(speed=xval))
> lines(xval, hat2, col="red", lty=2, lwd=2)
```

Based on what we've seen so far, the quadratic curve does not appear to fit the data much better than the line. Checking the summary and the p-value might lead us to believe that the quadratic term is not needed:

```
> summary(cars.lm2)
```

```
Call:
lm(formula = dist ~ speed + I(speed^2), data = cars)

Residuals:
   Min     1Q Median     3Q    Max
-28.72  -9.18  -3.19   4.63  45.15

Coefficients:
            Estimate Std. Error t value Pr(>|t|)
(Intercept)    2.470     14.817    0.17     0.87
speed          0.913      2.034    0.45     0.66
I(speed^2)     0.100      0.066    1.52     0.14

Residual standard error: 15.2 on 47 degrees of freedom
Multiple R-squared: 0.667,        Adjusted R-squared: 0.653
F-statistic: 47.1 on 2 and 47 DF,  p-value: 5.85e-12
```

The relevant physics suggests that stopping distance is, in fact, a nonlinear function of speed. An over-simplified model is

$$\text{distance} = k \text{ speed}^2$$

where k is a constant, which is inversely related to the acceleration (actually deceleration), which is assumed constant here. Because of the unrealistic assumption that k is independent of the deceleration, this model should be used only as a start. The actual deceleration will not be constant, and there is likely a fair bit of noise associated with it. Note that the error term, which we have not specified, is likely to be a function of `speed`.

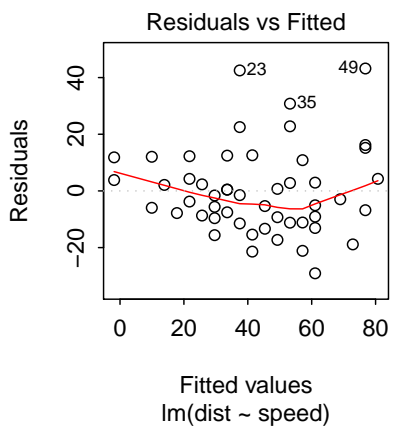

Figure 3: Plot of residuals versus fitted values, for the cars data.

Also, we have not consulted a residual plot. In view of the non-significant quadratic term, we examine the residual plot for the model with a linear term.

```
> plot(cars.lm, which=1, panel=panel.smooth)
```

```
> ## Code
> plot(cars.lm, which=1,
+      panel=panel.smooth)
```

In view of the clear trend in the plot of residuals, it seems wise to include the quadratic term.

Note however that the error variance (even after the trend from the residuals is taken out) is not constant, but increases with the fitted values. Alternatives are to try a weighted least-squares fit, or to try a variance-stabilizing transformation. If we are for-

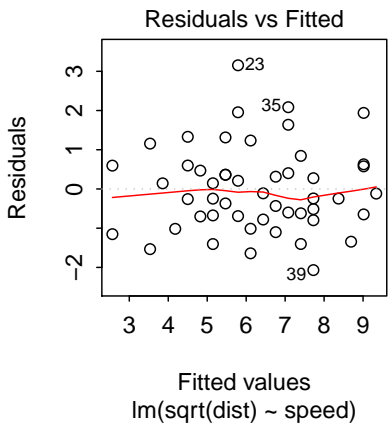

Figure 4: Residuals from the regression of the square root of distance on speed, for the car data.

tunate, a variance-stabilizing transformation may also reduce any trend that may be present. In particular, a square-root transformation seems to work well:

```
> ## Code
> cars.lm3 <- lm(sqrt(dist) ~ speed, data=cars)
> plot(cars.lm3, which=1, panel=panel.smooth)
```

Incidentally, the square root transformation is also indicated by the Box-Cox procedure (see exercise 5). This is seen from the output to either of

```
> boxcox(dist ~ speed, data=cars)
> boxcox(dist ~ I(speed^2), data=cars)
```

Exercise 5
In the data set `pressure` (*datasets*), examine the dependence of pressure on temperature. [The relevant theory is that associated with the Claudius-Clapeyron equation, by which the logarithm of the vapor pressure is approximately inversely proportional to the absolute temperature. For further details of the Claudius-Clapeyron equation, search on the internet, or look in a suitable reference text.]

First we ignore the Claudius-Clapeyron equation, and try to transform `pressure`. When the logarithmic transformation is too extreme, as happens in this case, a power transformation with a positive exponent may be a candidate. A square root transformation is a possibility:

```
> pressure$K <- pressure$temperature+273
> p.lm <- lm(I(pressure^.5) ~ K, data=pressure)
> plot(p.lm, which=1)
```

A systematic search for a smaller exponent is clearly required.

The Clausius-Clapeyron equation suggests that `log(pressure)` should be a linear function of `1/K`, where `K` is degrees kelvin.

```
> p.lm2 <- lm(log(pressure) ~  I(1/K), data=pressure)
> plot(p.lm2, which=1)
```

Consulting the residual plot, we see too much regularity. One point appears to be an outlier, and should be checked against other data sources. Some improvement is obtained by considering polynomials in the inverse of temperature. For example, the quadratic can be fit as follows:

```
> p.lm4 <- lm(log(pressure) ~  poly(1/K,2), data=pressure)
> plot(p.lm4, which=1)
```

The residual plot still reveals some unsatisfactory features, particularly for low temperatures. However, such low pressure measurements are notoriously inaccurate. Thus, a weighted least-squares analysis would probably be more appropriate.

*Exercise 6**
Look up the help page for the function `boxcox()` from the *MASS* package, and use this function to determine a transformation for use in connection with Exercise 5. Examine diagnostics for the regression fit that results following this transformation. In particular, examine the plot of residuals against temperature. Comment on the plot. What are its implications for further investigation of these data?

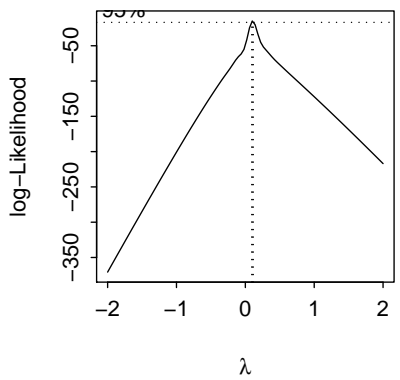

Figure 5: Boxcox plot, for pressure versus degrees Kelvin

The Box-Cox procedure can be applied to the pressure data as follows:

```
> ## Code
> boxcox(pressure ~ K,
+        data=pressure)
```

This suggests a power of around 0.1, so that we might fit the model using

```
lm(I(pressure^.1) ~ K, data=pressure)
```

However, remembering that the physics suggests a transformation of temperature, we should really look at the dependence of `pressure` on `1/K`, thus:

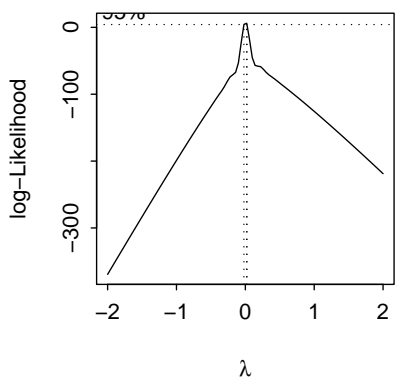

Figure 6: Boxcox plot, for pressure versus $1/K$

The result is

```
> ## Code
> boxcox(pressure ~ I(1/K), data=pressure)
```

This shows clearly that the logarithmic transformation is likely to be helpful. (However check the effect of the Box-Cox transformation on the trend.)

Exercise 7
Annotate the code that gives panels B and D of Figure 5.4, explaining what each function does, and what the parameters are.

```
library(DAAG)     # loads the DAAG library
attach(ironslag)  # attaches data frame contents to search path
par(mfrow=c(2,2)) # enables a 2x2 layout on the graphics window
ironslag.lm <- lm(chemical ~ magnetic)
                  # regress chemical on magnetic
chemhat <- fitted(ironslag.lm)  # assign fitted values to chemhat
res <- resid(ironslag.lm)       # assign residuals to res
## Figure 5.4B
plot(magnetic, res, ylab = "Residual", type = "n")  # type = "n"
                  # Set up axes with correct ranges, do not plot
panel.smooth(magnetic, res, span = 0.95)  # plots residuals
                  # vs predictor, & adds a lowess smooth; f=span
## Figure 5.4D
sqrtabs <- sqrt(abs(res))  # square root of abs(residuals)
plot(chemhat, sqrtabs, xlab = "Predicted chemical",
     ylab =  expression(sqrt(abs(residual))), type = "n")
                  # suppressed plot again, as above
panel.smooth(chemhat, sqrtabs, span = 0.95)
                  # plot sqrt(abs(residuals)) vs fitted values
                  # add lowess smooth, with f=span
detach(ironslag)  # remove data frame contents from search path
```

Exercise 8
The following code gives the values that are plotted in the two panels of Figure 5.5.

```
## requires the data frame ironslag (DAAG)
ironslag.loess <- loess(chemical ~ magnetic, data=ironslag)
chemhat <- fitted(ironslag.loess)
res2 <- resid(ironslag.loess)
sqrtabs2 <- sqrt(abs(res2))
```

Using this code as a basis, create plots similar to Figure 5.5A and 5.5B. Why have we preferred to use `loess()` here, rather than `lowess()`? [Hint: Is there a straightforward means for obtaining residuals from the curve that `lowess()` gives? What are the x-values, and associated y-values, that `lowess()` returns?]

Obtaining residuals from `lowess()` is problematic because the fitted data are sorted according to the predictor variable upon output.

One way of obtaining residuals upon use of `lowess()` is to sort the data beforehand as below:

```
> ironsort <- ironslag[order(ironslag$magnetic),]
> attach(ironsort)
> ironsort.lw <- lowess(magnetic, chemical)
> ironsort.resid <- chemical - ironsort.lw$y
```

Once we have the residuals (either from `loess()` or from `lowess()`), we may proceed to obtain the plots in Figure 5.5. One way is as follows:

```
> plot(ironsort.resid ~ magnetic, lwd=2, xlab="Magnetic", ylab="Residual")
> lines(lowess(magnetic, ironsort.resid, f=.8), lty=2)
```

To obtain the plot in Figure 5.5B, we could then do the following:

```
> sqrtabs2 <- sqrt(abs(ironsort.resid))
> plot(sqrtabs2 ~ ironsort.lw$y, xlab="Predicted chemical",
+      ylab=expression(sqrt(Residual)))
> lines(lowess(ironsort.lw$y, sqrtabs2, f=.8))
> detach(ironsort)
```

One could also use `loess()` instead of `lowess()`.

Exercise 10
Write a function which simulates simple linear regression data from the model

$$y = 2 + 3x + \varepsilon$$

where the noise terms are independent normal random variables with mean 0 and variance 1.
Using the function, simulate two samples of size 10. Consider two designs: first, assume that the x-values are independent uniform variates on the interval $[-1, 1]$; second, assume that half of the x-values are -1's, and the remainder are 1's. In each case, compute slope estimates, standard error estimates and estimates of the noise standard deviation. What are the advantages and disadvantages of each type of design?

```
> ex10fun <-
+   function(x=runif(n), n=20){
+     eps <- rnorm(n)
+     y <- 2 + 3*x + eps
+     lm(y ~ x)
+   }
> summary(ex10fun())

Call:
lm(formula = y ~ x)

Residuals:
    Min      1Q  Median      3Q     Max
-1.8855 -0.6041 -0.0552  0.6178  2.3180

Coefficients:
            Estimate Std. Error t value Pr(>|t|)
(Intercept)    2.758      0.427    6.45  4.5e-06
x              2.127      0.835    2.55    0.020

Residual standard error: 0.991 on 18 degrees of freedom
Multiple R-squared: 0.265,        Adjusted R-squared: 0.224
F-statistic: 6.48 on 1 and 18 DF,  p-value: 0.0202

> summary(ex10fun(x=rep(c(-1,1), c(10,10))))
```

```
Call:
lm(formula = y ~ x)

Residuals:
    Min      1Q  Median      3Q     Max
-1.5157 -0.5944 -0.0867  0.4167  2.0823

Coefficients:
            Estimate Std. Error t value Pr(>|t|)
(Intercept)    1.516      0.219    6.92  1.8e-06
x              3.085      0.219   14.07  3.7e-11

Residual standard error: 0.98 on 18 degrees of freedom
Multiple R-squared: 0.917,        Adjusted R-squared: 0.912
F-statistic:  198 on 1 and 18 DF,  p-value: 3.74e-11
```

Notice the substantial reduction in the SE for the intercept, and the even larger reduction in the SE for the slope, for the design that divides the sample points equally between the two ends of the interval.

This reduction in the SEs is of course a benefit. The disadvantage is that there is no possibility to check, with the second design, whether the assumed form of regression relationship is correct.

Note: The estimate and variance of the intercept are:

$$a = \bar{y} - b\bar{x}; \quad \text{var}[a] = \sigma^2/n + \frac{\sigma^2}{n\sum(x-\bar{x})^2}$$

The estimate and variance of the intercept are:

$$b = \frac{\sum(x-\bar{x})\bar{y}}{n\sum(x-\bar{x})^2} \quad \text{var}[b] = \frac{\sigma^2}{n\sum(x-\bar{x})^2}$$

Here $\sigma = 1$.

For a uniform random variable on [-1, 1], it can be shown that the variance is $\frac{1}{3}$. It follows that $\text{E}[\sum(x-\bar{x})^2] = \frac{n-1}{3}$. When sample points are divided equally between the two ends of the interval, $\sum(x-\bar{x})^2 = n$. The ratio of the expected SE for the slope in the first design to the SE in the second design is then $\sqrt{\frac{(n-1)}{3n}}$. Here, this ratio is approximately 0.56. Asymptotically, it is approximately 0.58.